



MATEMATIKK MÅLARK A



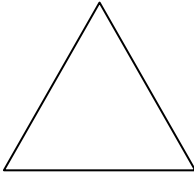
JEG VET HVA DISSE BEGREPENE BETYR:

LENGST	STØRST	HØYEST	BEGYNNE	FORAN
KORTEST	MINST	LAVEST	SLUTTE	VED SIDEN AV
				MELLOM
				BAK


JEG VET HVA DISSE FORMENE HETER:



SIRKEL



TREKANT



KVADRAT



REKTANGEL